Naam:……

Datum:……...

Graad: MCV 2.2 **Theorieoefening 66**

Voorzie onderstaande toonladders van de juiste voortekening!

la klein

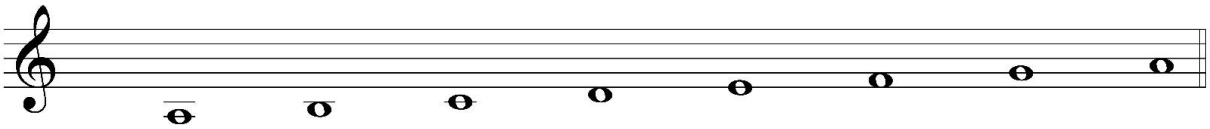

re klein

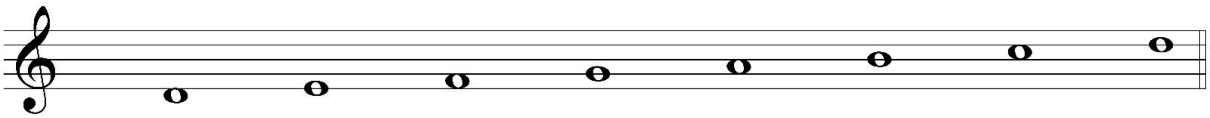

sol klein

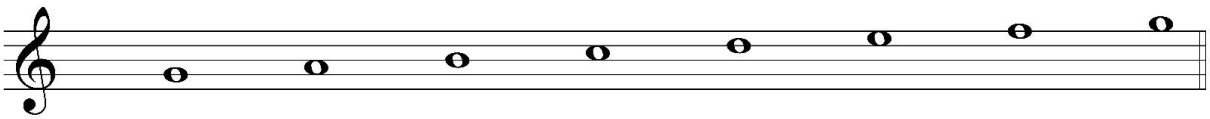

fa klein

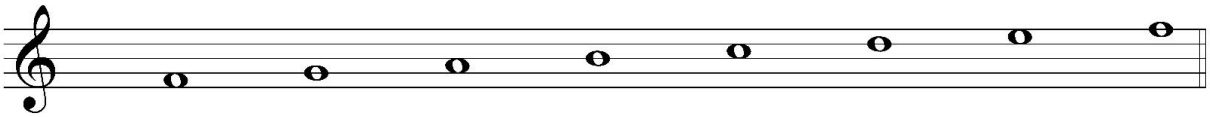

mi klein

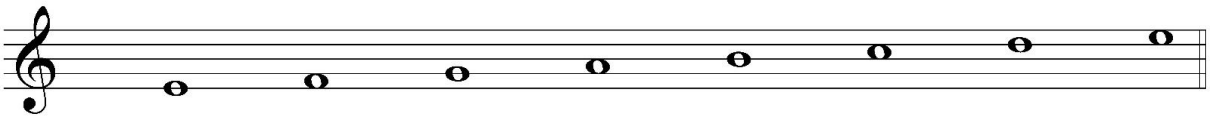

© Boordevol muziek