Naam:……

Datum:……...

Graad: MCV 2.2 **Theorieoefening 65**

Voorzie onderstaande toonladders van de juiste voortekening!

Sol Groot

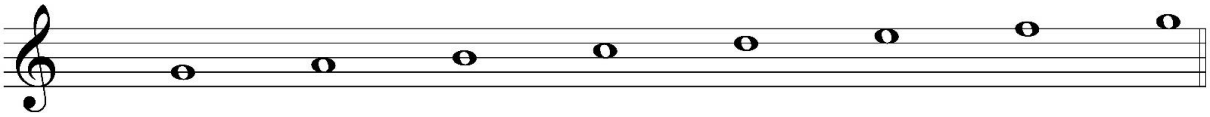

Do Groot

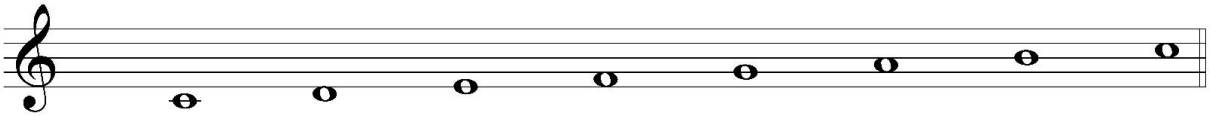

La Groot

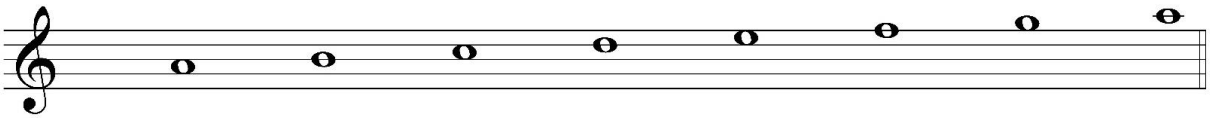

Fa Groot

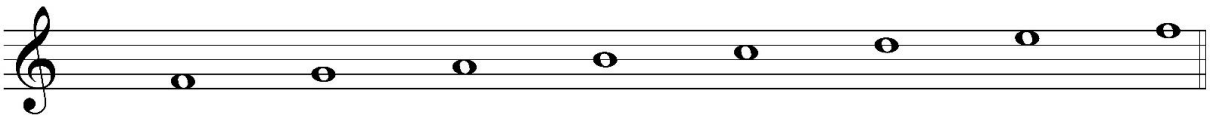

Sib Groot

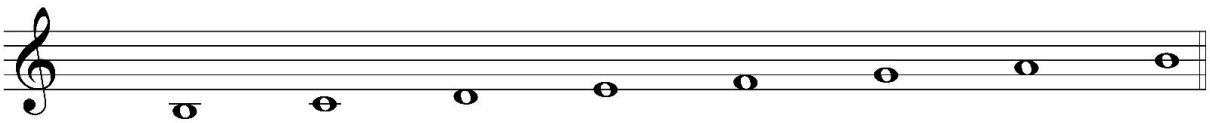

© Boordevol muziek